Maths homework – Year 2

Q1.

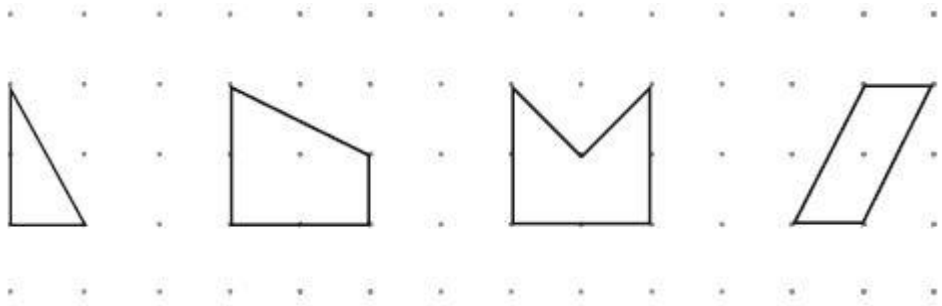

Tick the shape that has a line of symmetry.

Q2.

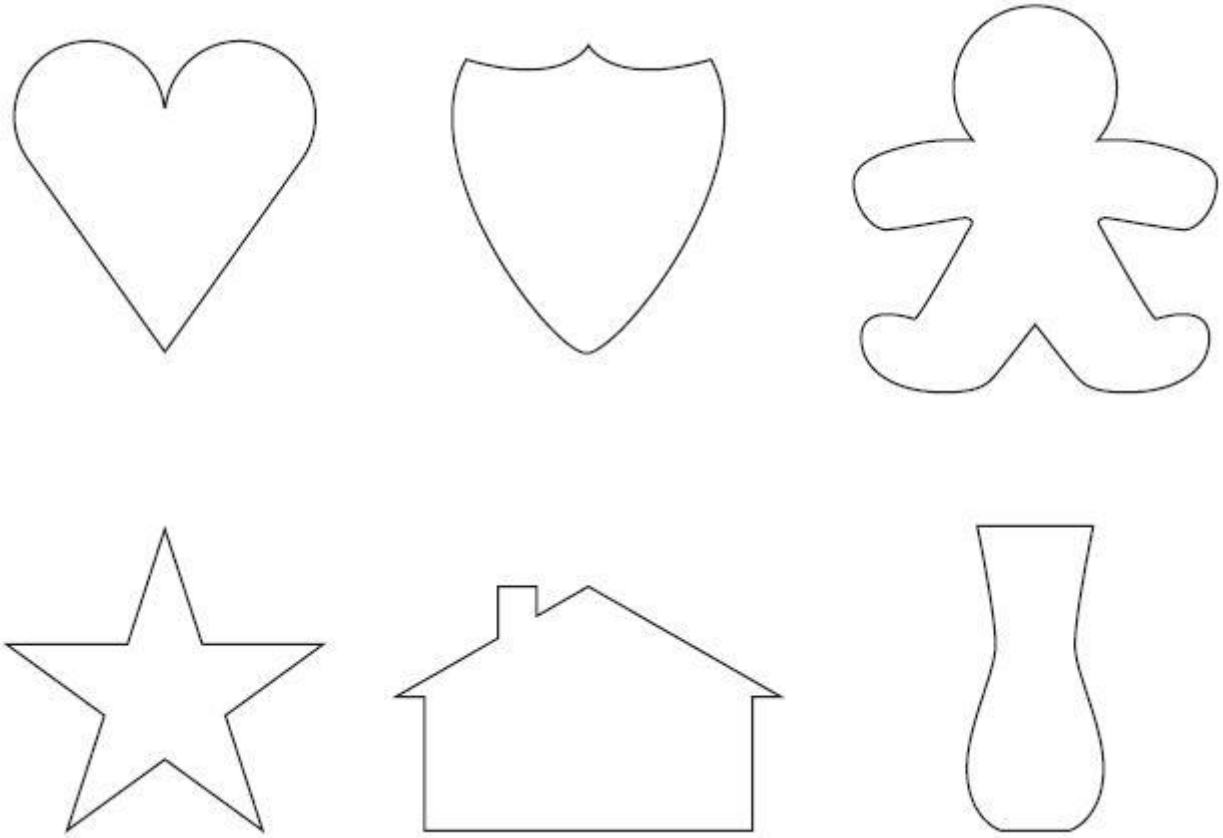

Tick the shape that does **not** have a line of symmetry.

Q3.

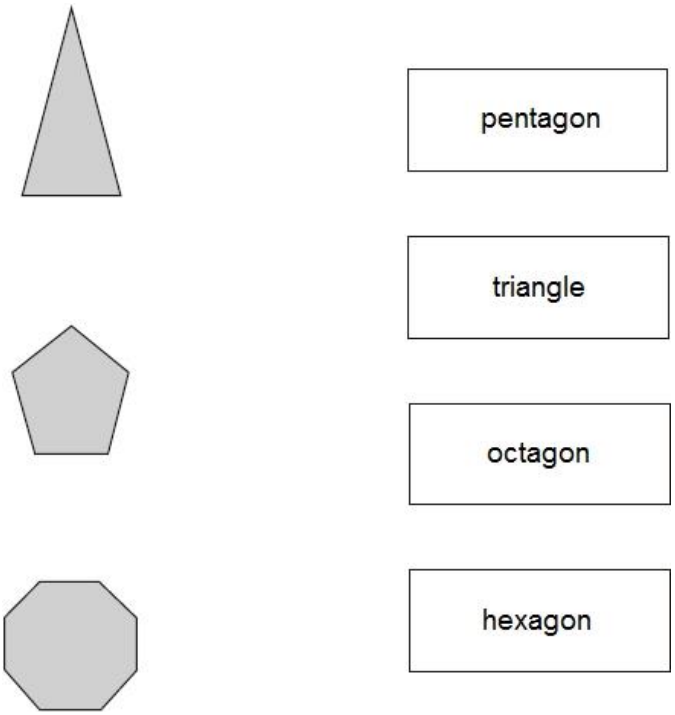

Draw lines to match the shapes to their names.

Q4.

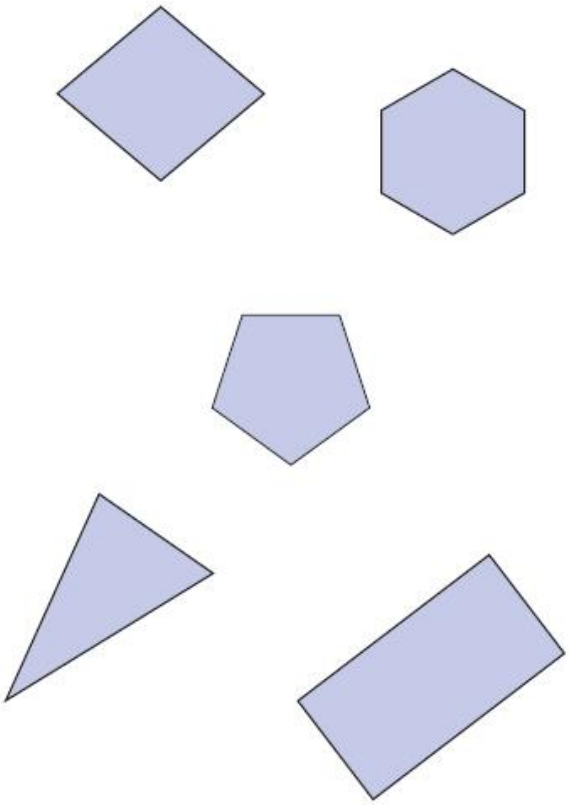

Look at the shapes.

Tick (✓) the hexagon.